Name: _____

Human Gnomon

- Measure the length of your shadow record the measurements in the chart below.

Student	Time	Shadow Length

- After measuring and recording your data, answer these questions.

1. How did the length of the shadow change?

_____

_____

2. Did the position of the shadow change?

_____

3. Did the position of sun in the sky change ?

_____

4. Why do you think the shadow length and position changed during the day?

_____

_____

© 2009 Green Education Foundation (GEF) *Fostering the next generation of environmental stewards.* All rights reserved.
www.GreenEducationFoundation.org